The answer was 4 legs.

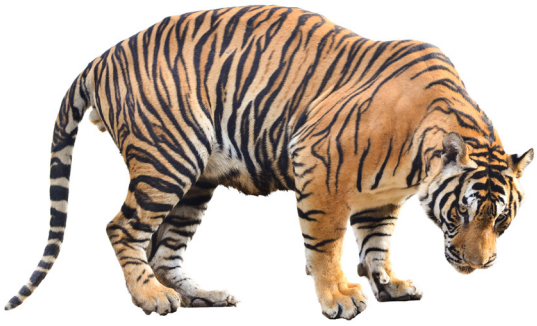

How many Tigers?

The answer was 8 legs.

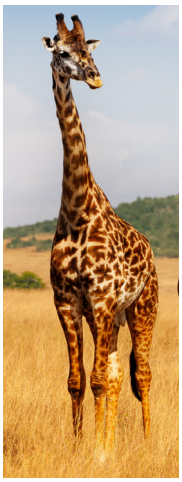

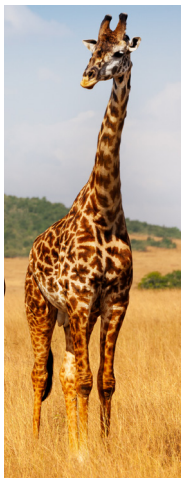

How many Giraffes?

The answer was 12 legs.

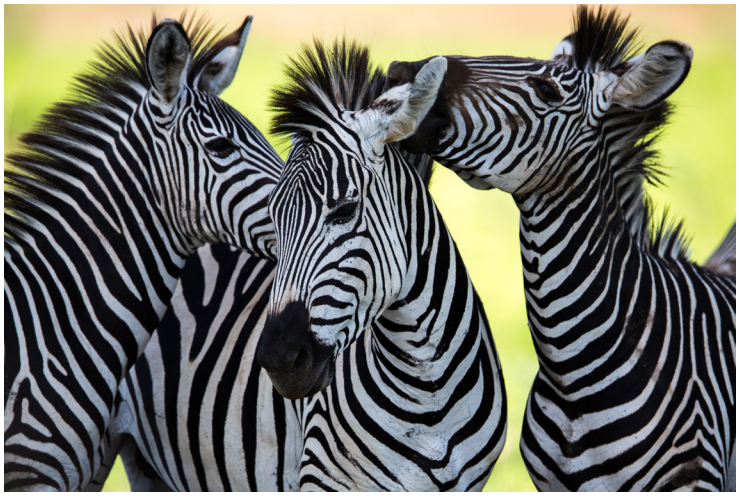

How many Zebras?

The answer was 16 legs.

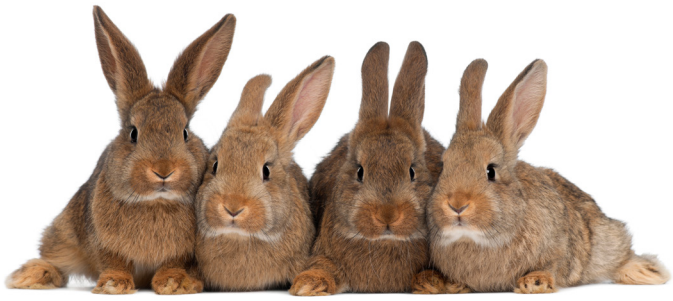

How many Rabbits?

The answer was 20 legs.

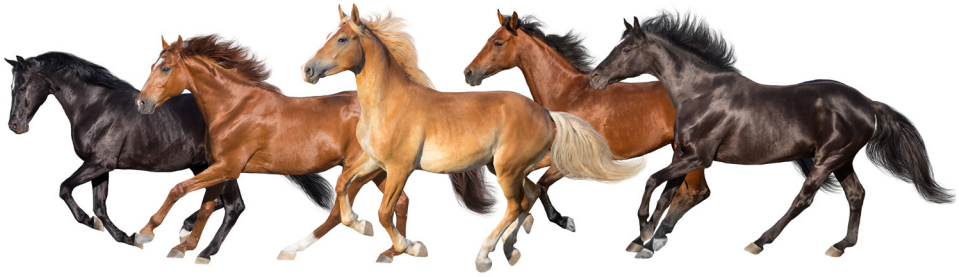

How many Horses?

The answer was 24 legs.

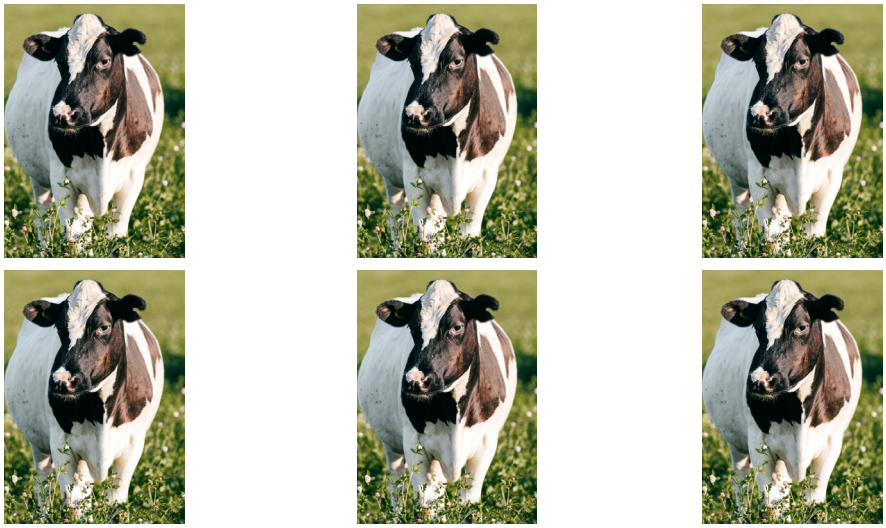

How many Cows?

The answer was 28 legs.

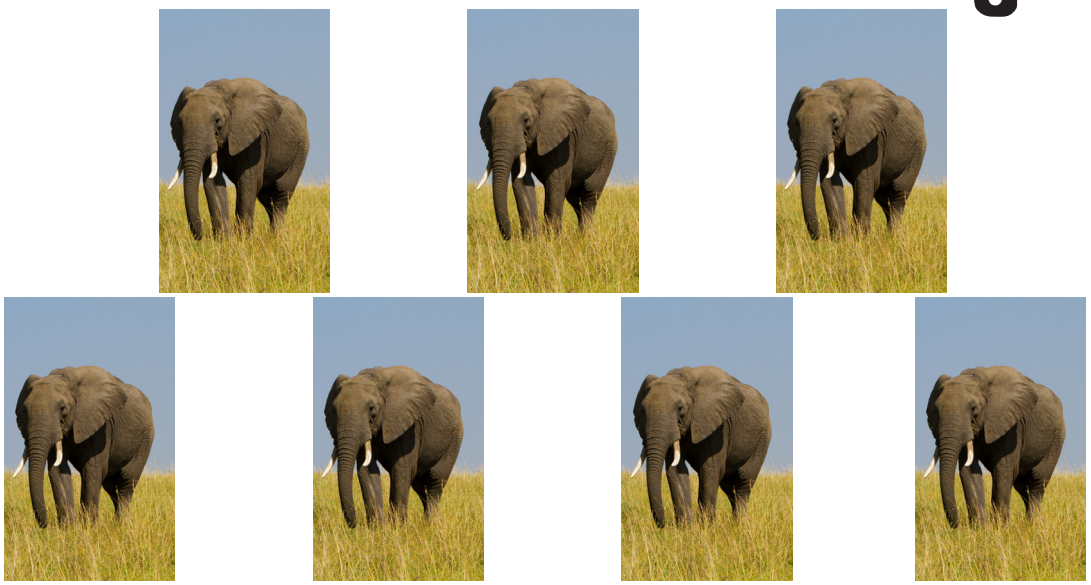

How many Elephants?

The answer was 32

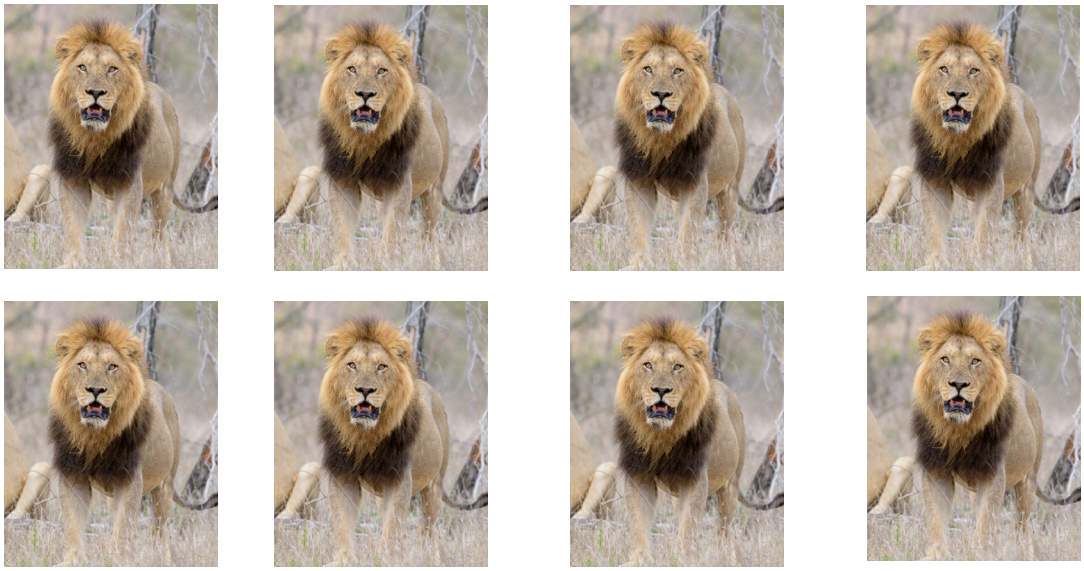

How many Lions?

The answer was 36

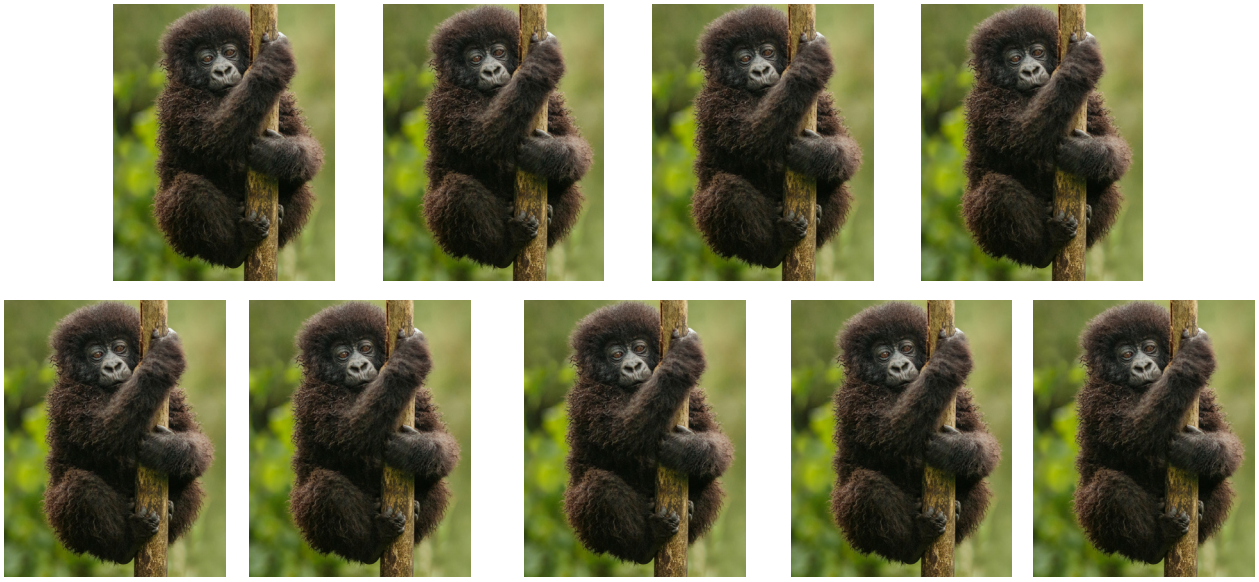

How many Monkeys?

The answer was 40 legs.

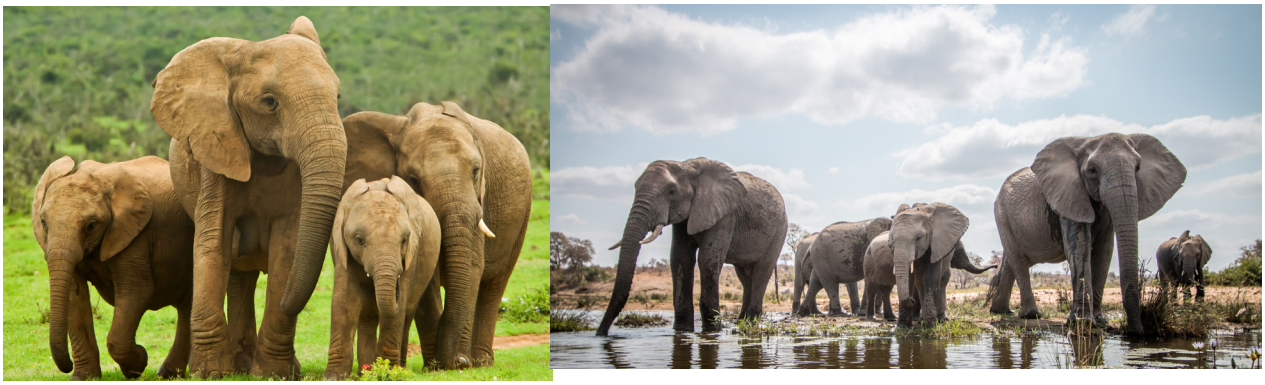

How many Elephants?